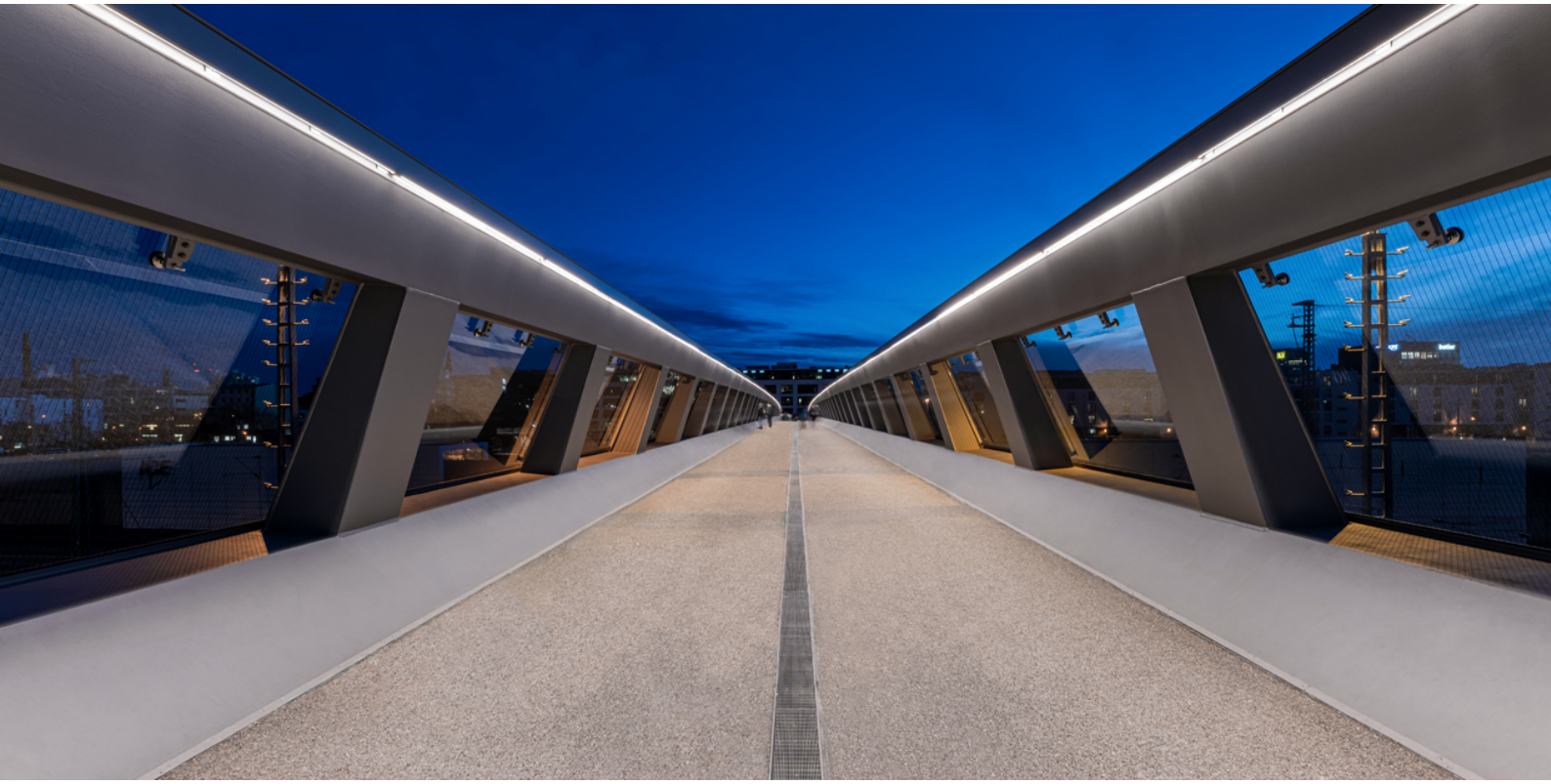

Benchmark Example No. 4

Tie Rod with Lateral Loading

SOFiSTiK | 2022

VERiFiCATiON
BE4 Tie Rod with Lateral Loading

VERiFiCATiON Manual, Service Pack 2022-12 Build 74

Copyright © 2023 by SOFiSTiK AG, Nuremberg, Germany.

SOFiSTiK AG

HQ Nuremberg
Flataustraße 14
90411 Nürnberg
Germany

T +49 (0)911 39901-0
F +49(0)911 397904

Office Garching
Parkring 2
85748 Garching bei München
Germany

T +49 (0)89 315878-0
F +49 (0)89 315878-23

info@sofistik.com
www.sofistik.com

This manual is protected by copyright laws. No part of it may be translated, copied or reproduced, in any form or by any means, without written permission from SOFiSTiK AG. SOFiSTiK reserves the right to modify or to release new editions of this manual.

The manual and the program have been thoroughly checked for errors. However, SOFiSTiK does not claim that either one is completely error free. Errors and omissions are corrected as soon as they are detected.

The user of the program is solely responsible for the applications. We strongly encourage the user to test the correctness of all calculations at least by random sampling.

Front Cover

Arnulfsteg, Munich Photo: Hans Gössing

Overview	
Element Type(s):	B3D
Analysis Type(s):	STAT, GNL
Procedure(s):	
Topic(s):	
Module(s):	ASE
Input file(s):	tie_rod.dat

1 Problem Description

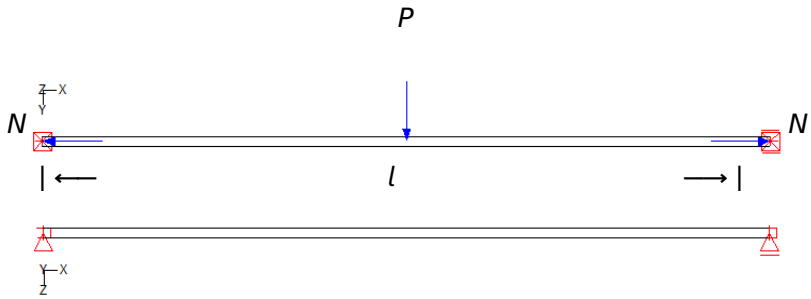

Figure 1: Tie Rod

A tie rod is subjected to the action of a tensile force N and a lateral load P applied at the middle as shown in Fig. (1). Determine the maximum deflection δ_{max}, the slope θ at the left-hand end and the maximum bending moment M_{max}. In addition, compare these three quantities for the case of the unstiffned tie rod ($N = 0$).

2 Reference Solution

The combination of direct axial force and lateral load applied at a beam influences the reaction of the structure. Assuming that the lateral force acts in one of the principal planes of the beam and that the axial force is centrally applied by two equal and opposite forces, the expressions for the deflections can be derived from the differential equations of the deflection curve of the beam [1]. Under tension, the maximum deflections of a laterally loaded beam decrease whereas under compression they increase. The moments of the structure are influenced accordingly.

For the simple problem of a beam with hinged ends, loaded by a single force P at the middle, the maximum deflection at the middle is:

$$\delta_{max} = \frac{Pl^3}{48EI}, \tag{1}$$

where l is the lenght of the beam and EI its flexural rigidity. The slope θ at both ends is:

$$\theta = \pm \frac{Pl^2}{16EI}. \tag{2}$$

The maximum value of the bending moment at the middle is:

$$M_{max} = \frac{Pl}{4}. \tag{3}$$

When now the structure (Fig. 1) is submitted to the action of tensile forces N in addition to the initial lateral load P, the deflection at the middle becomes [1]:

$$\delta_{max} = \frac{Pl^3}{48EI} \cdot \frac{u - \tanh u}{\frac{1}{3}u^3}, \tag{4}$$

where $u^2 = Nl^2/4EI$. The first factor in Eq. (4) represents the deflection produced by the lateral load P acting alone. The second factor indicates in what proportion the deflection produced by P is magnified by the axial tensile force N, respectively. When N is small, it approaches unity, which indicates that under this condition the effect on the deflection of the axial force is negligible. The expressions for the moment and the slopes can be derived accordingly [1].

3 Model and Results

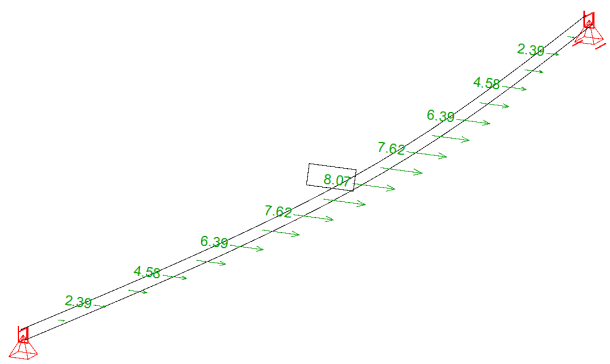

Figure 2: Deformed Structure [mm]: $N \neq 0$

The properties of the model are defined in Table 1 and the results are presented in Table 2. Fig. 2 shows the deformed structure under tension and lateral loading.

Table 1: Model Properties

Material Properties	Geometric Properties	Loading
$E = 30000\,MPa$	$l = 2\,m$	$P = 0.1\,kN$
	$h = 30\,mm$	$N = 0.1\,kN$
	$b = 30\,mm$	
	$I = 6.75 \times 10^{-8}\,m^4$	

Table 2: Results

	$N = 0$	Ref.	$N \neq 0$	Ref.
$\delta_{max}\,[m]$	0.00823	0.00823	0.00807	0.00807
$M_{max}\,[kNm]$	0.05000	0.05000	0.04919	0.04919
$\theta\,[rad]$	0.01235	0.01235	0.01210	0.01210

4 Conclusion

This example presents the influence of axial forces applied at a laterally loaded beam. The case of a tie rod is examined and the maximum deflections and moment are derived. It has been shown that the behaviour of a beam under the combination of direct axial force and lateral load can be adequately captured.

5 Literature

[1] S. Timoshenko. *Strength of Materials, Part II, Advanced Theory and Problems*. 2nd. D. Van Nostrand Co., Inc., 1940.